FMW

Name: _____

Addition

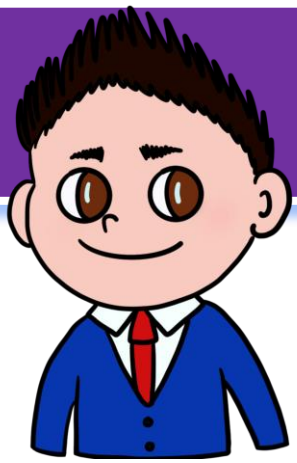

Grade 1 Addition Worksheet

Find the sum.

1. 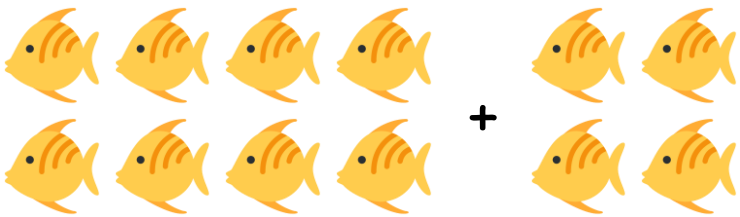 + = _____

2. 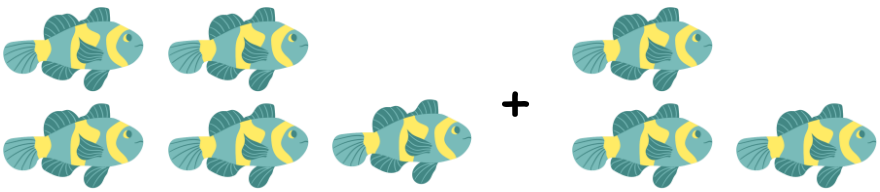 + = _____

3. 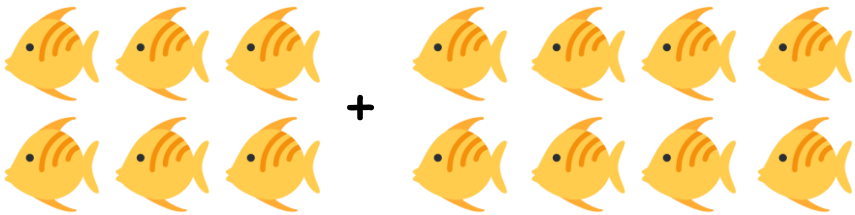 + = _____

4. 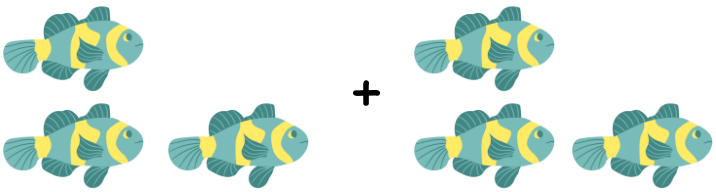 + = _____

5. 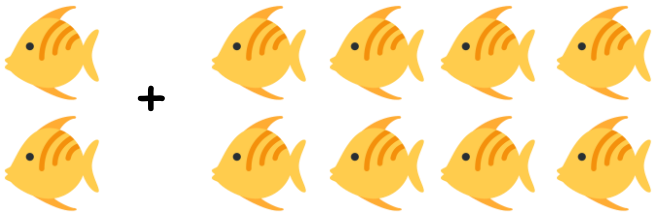 + = _____

6. 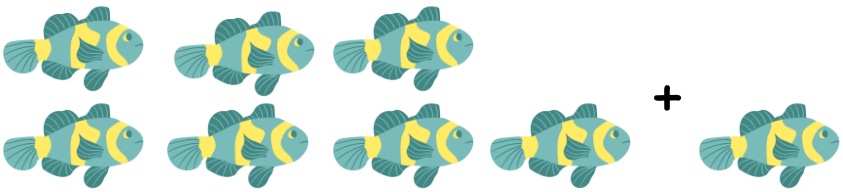 + = _____

© Freemathworksheets 2021

FMW

Name: _____

Addition

Grade 1 Addition Worksheet

Find the sum.

1. 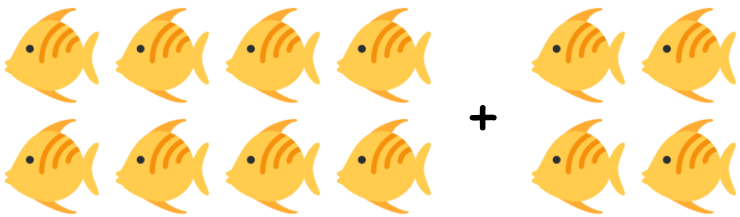 = 12

2. 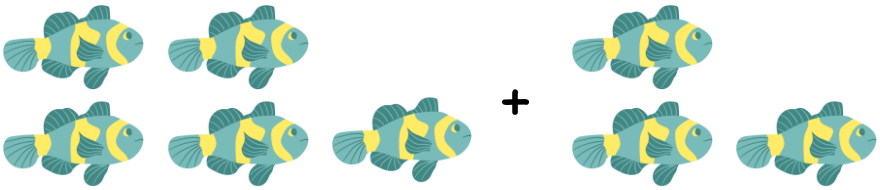 = 8

3. 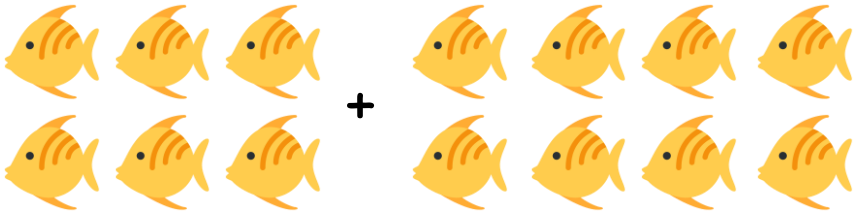 = 14

4. 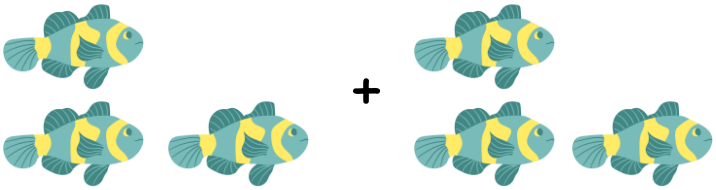 = 6

5. 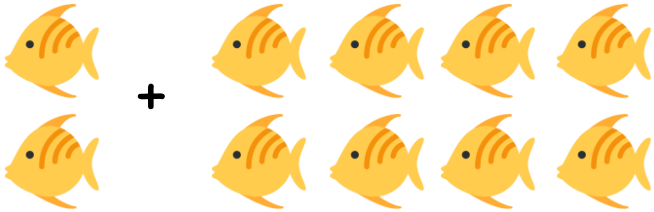 = 10

6. 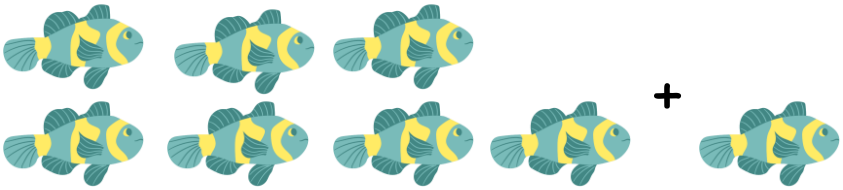 = 8

© Freemathworksheets 2021