FMW

Name: _____

Subtraction

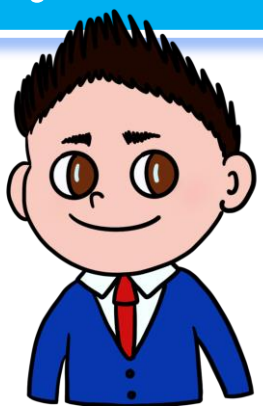

Grade 1 Subtraction Worksheet

Subtract to find the answer.

1. 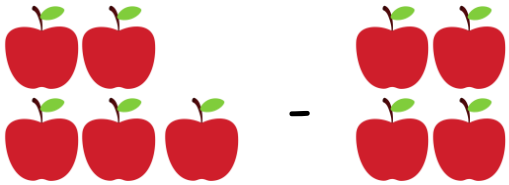 = _____

2. 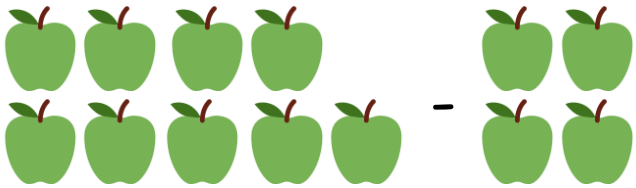 = _____

3. 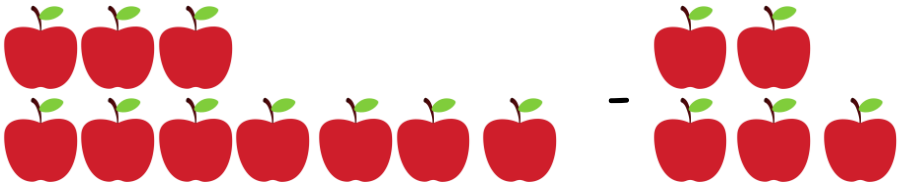 = _____

4. 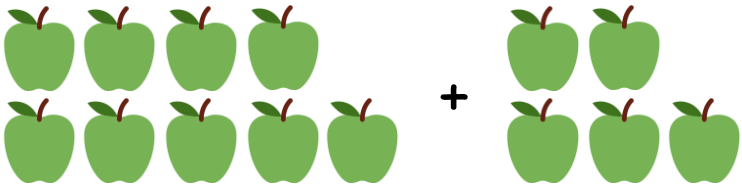 = _____

5. 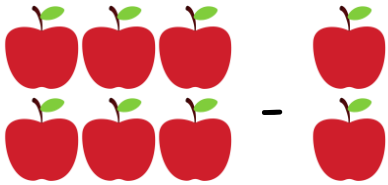 = _____

6. 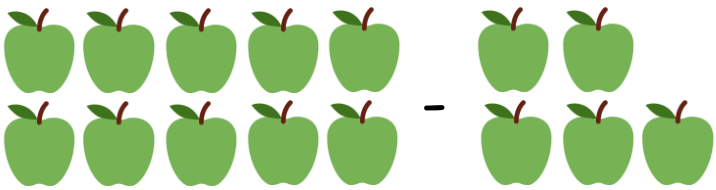 = _____

© Freemathworksheets 2021

FMW

Name: _____

Subtraction

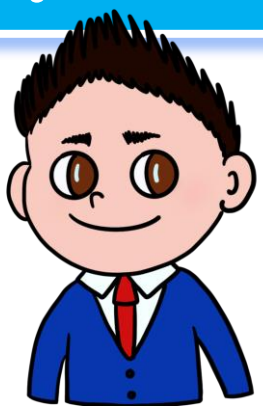

Grade 1 Subtraction Worksheet

Subtract to find the answer.

1. 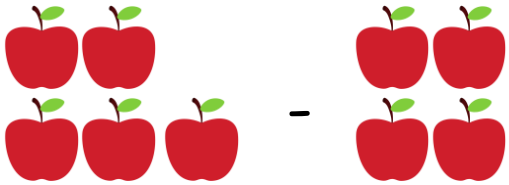 = 1

2. 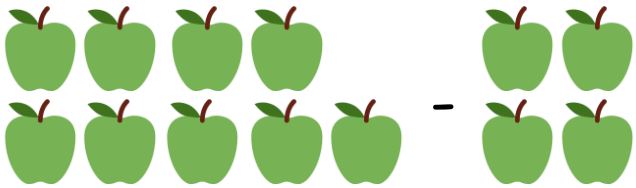 = 5

3. 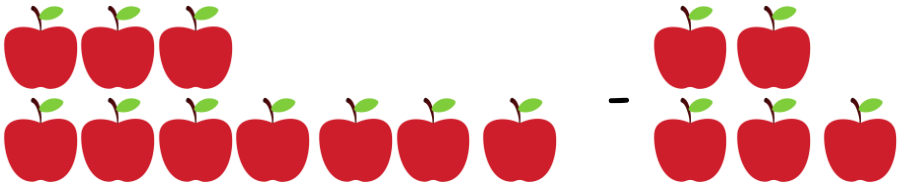 = 5

4. 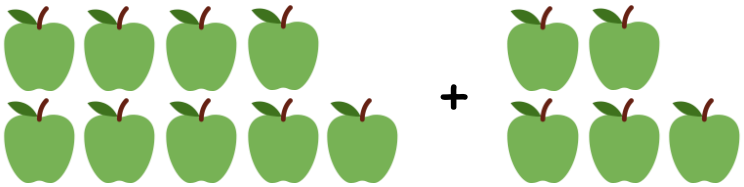 = 4

5. 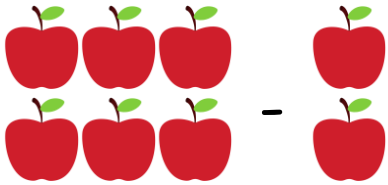 = 4

6. 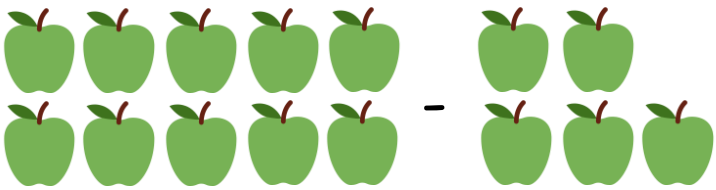 = 5

© Freemathworksheets 2021