FMW

Name: _____

Subtraction

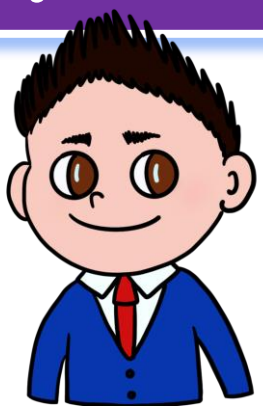

Grade 1 Subtraction Worksheet

Subtract to find the answer.

1. 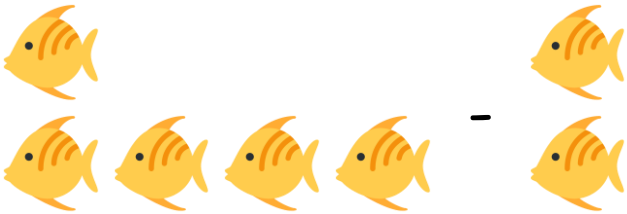 - = _____

2. 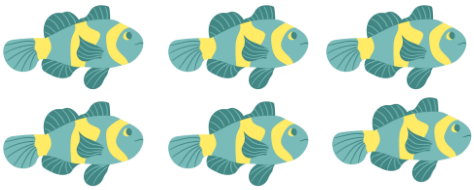 + 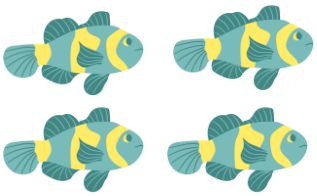 = _____

3. 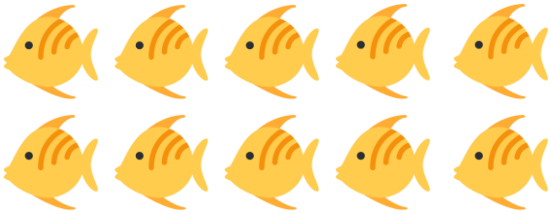 - 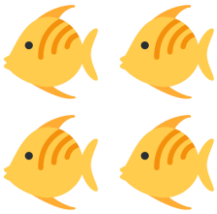 = _____

4. 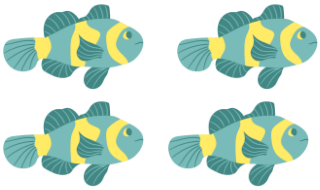 + 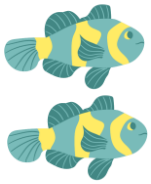 = _____

5. 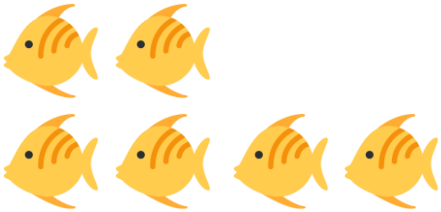 - 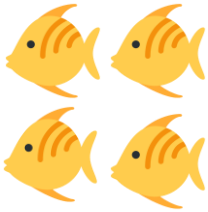 = _____

6. 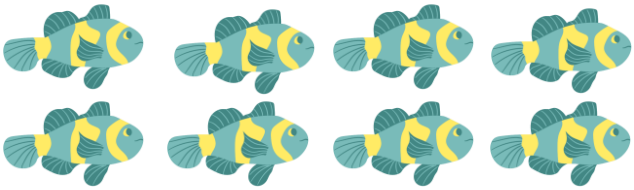 - 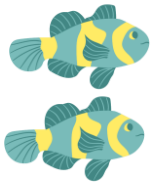 = _____

© Freemathworksheets 2021

FMW

Name: _____

Subtraction

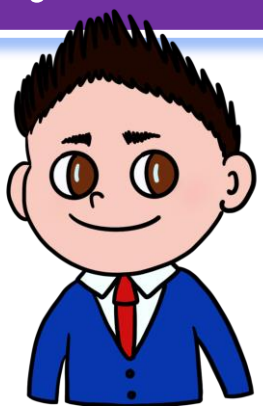

Grade 1 Subtraction Worksheet

Subtract to find the answer.

1. 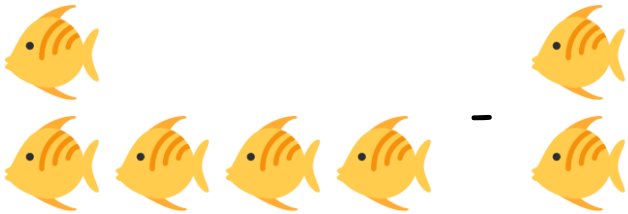 - = 3

2. 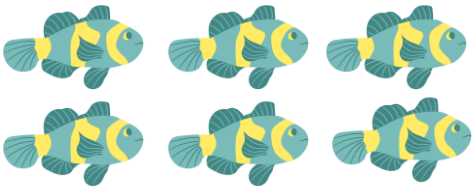 + 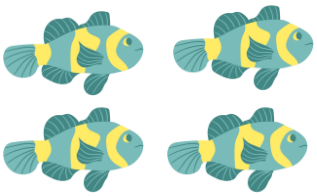 = 2

3. 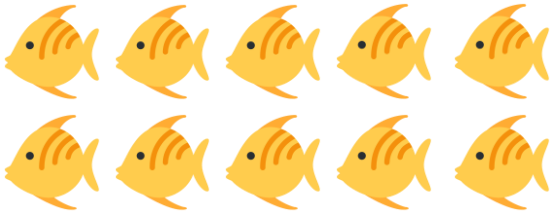 - 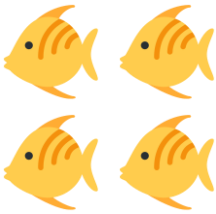 = 6

4. 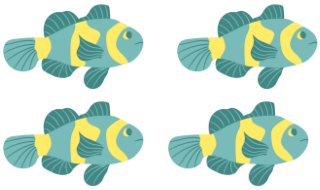 + 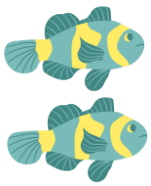 = 2

5. 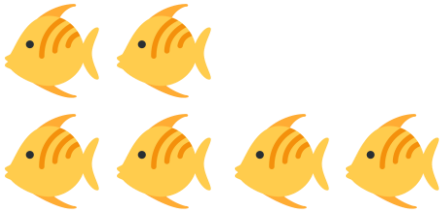 - 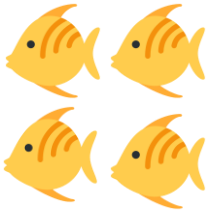 = 2

6. 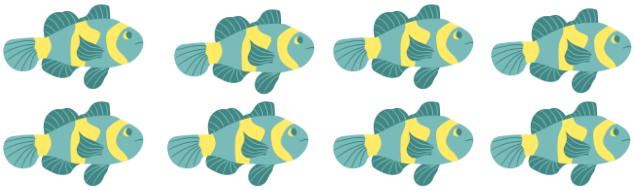 - 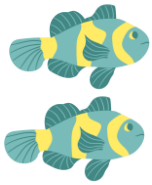 = 6

© Freemathworksheets 2021