FMW

Name: _____

Subtraction

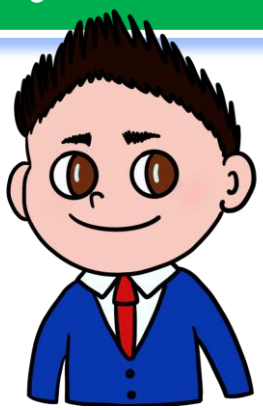

Grade 1 Subtraction Worksheet

Subtract to find the answer.

1. 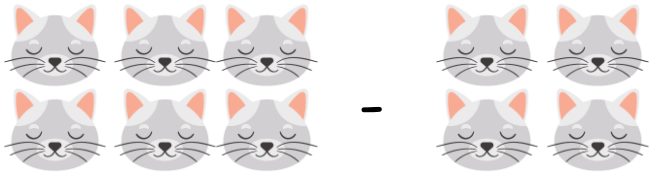 - = _____

2. 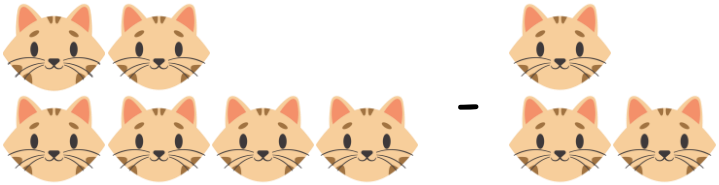 - = _____

3. 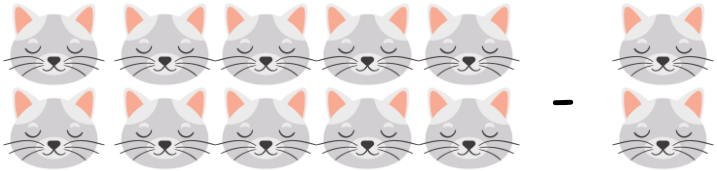 - = _____

4. 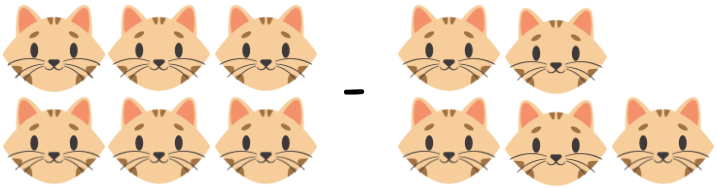 - = _____

5. 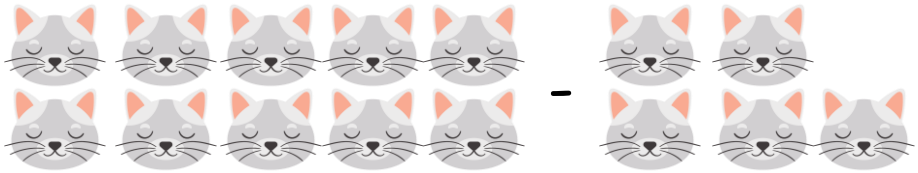 - = _____

6. 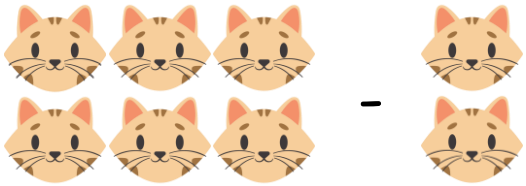 - = _____

© Freemathworksheets 2021

FMW

Name: _____

Subtraction

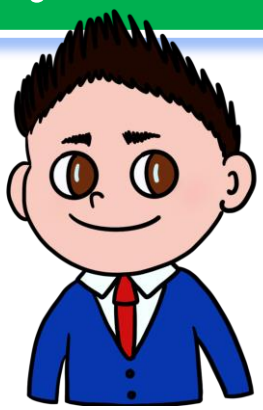

Grade 1 Subtraction Worksheet

Subtract to find the answer.

1. 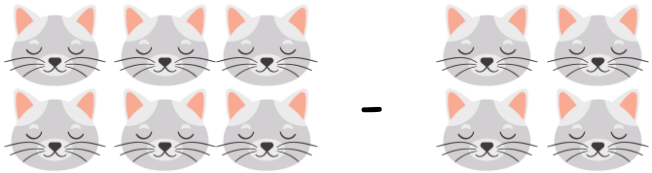 = 2

2. 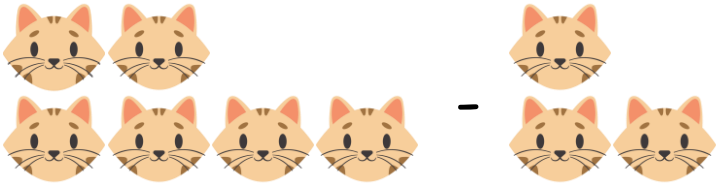 = 3

3. 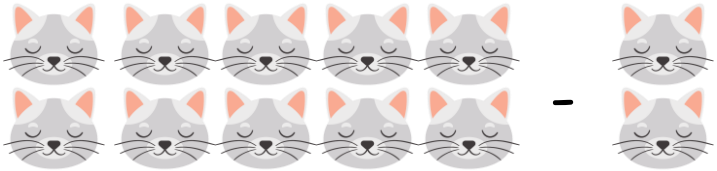 = 8

4. 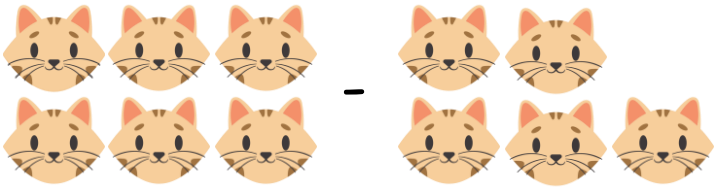 = 1

5. 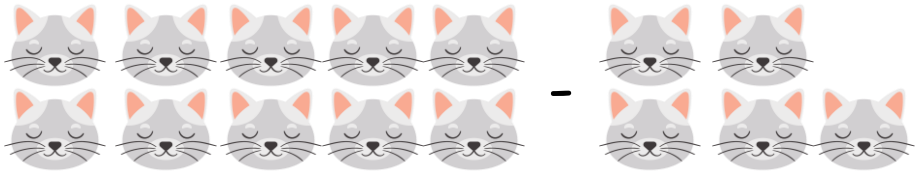 = 5

6. 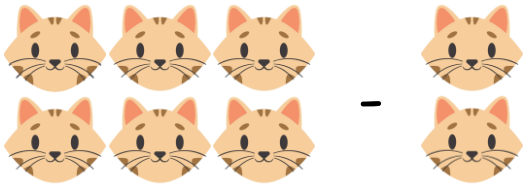 = 4

© Freemathworksheets 2021