Mental Math Activities

Includes:

- 5 more & 5 less
- 10 more & 10 less
- Double & Half
- Dice Game
- Mental Math Wheel
- Mental Math Squares

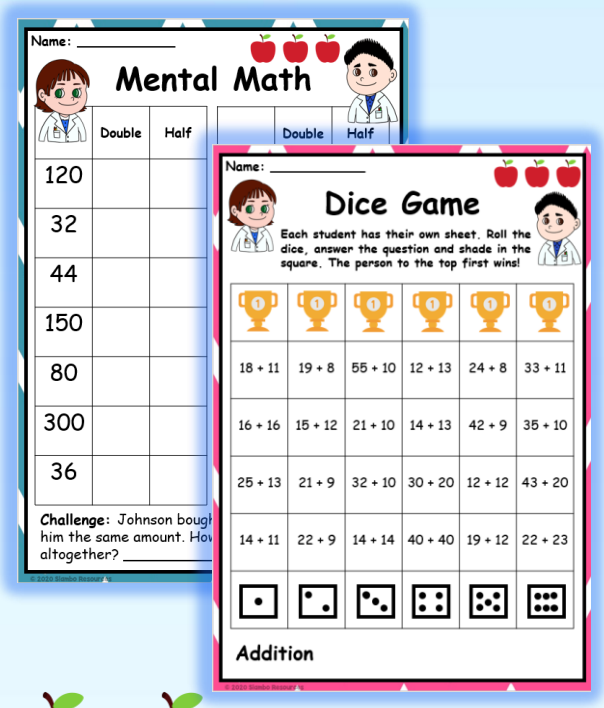

Differentiated Tasks

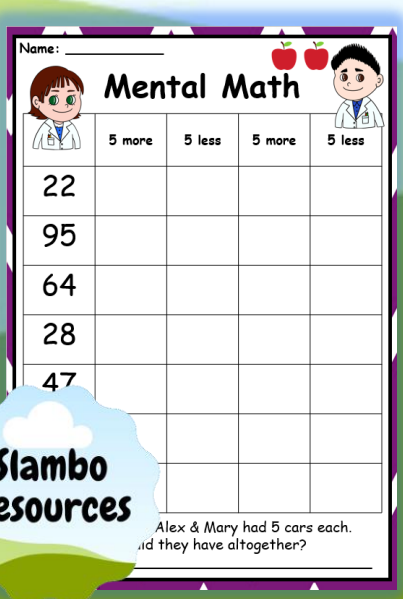

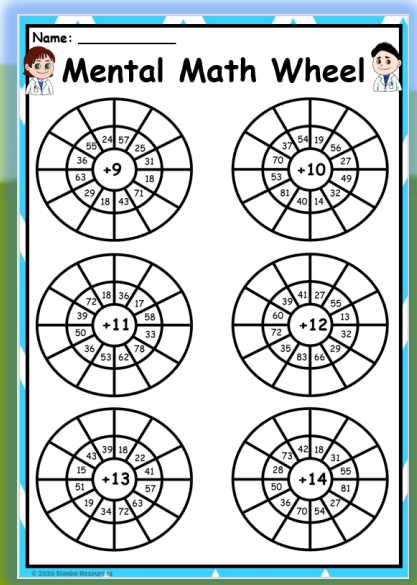

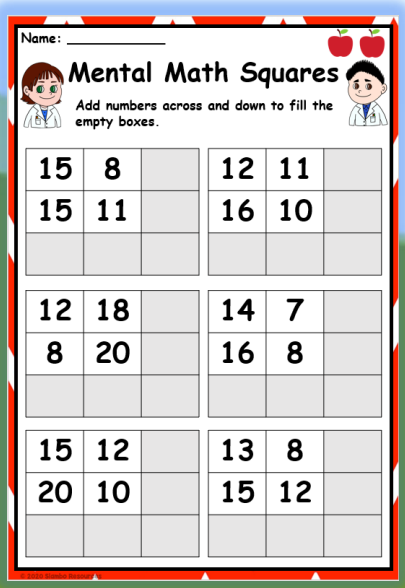

Slambo Resources

Contents

#1 5 more 5 less – Easy

#2 5 more 5 less – Hard

#3 10 more 10 less - 1

#4 10 more 10 less - 2

#5 Double & Half – Under 100

#6 Double & Half – Over 100

#7 Dice Game – Addition 1

#8 Dice Game – Addition 2

#9 Dice Game – Subtraction 1

#10 Dice Game – Subtraction 2

#11 Dice Game – Addition & Subtraction

#12 Mental Math Wheel – 3 to 8

#13 Mental Math Wheel – 9 to 14

#14 Mental Math Wheel – Blank Wheels

#15 Mental Math Squares – Easy

#16 Mental Math Squares – Medium

#17 Mental Math Squares – Hard

#18 Mental Math Squares – Blank

Preview

© 2020 Slambo Resources

Name: _____

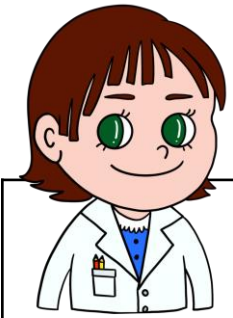

Mental Math

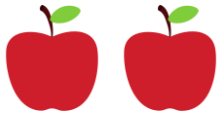

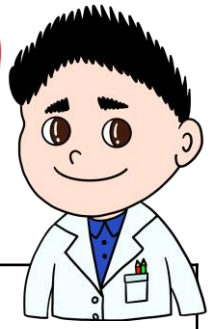

	5 more	5 less	10 more	10 less
22				
95				
64				
28				
47				
36				
15				

Preview

Challenge: Simon, Alex & Mary had 5 cars each. How many cars did they have altogether?

_____

© 2020 Slambo Resources

Name: _____

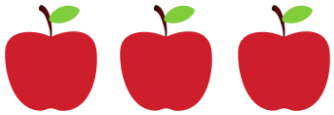

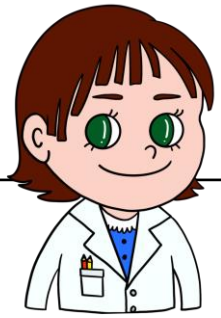

Mental Math

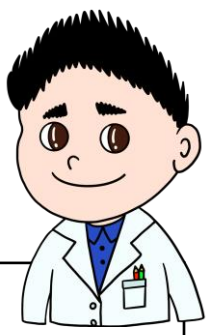

	5 more	5 less	10 more	10 less
149				
731				
228				
598				
215				
874				
665				

Preview

Challenge: Paul got $10 each week for pocket money. How much did he have after 4 weeks?

_____

© 2020 Slambo Resources

Name: _____

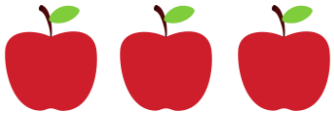

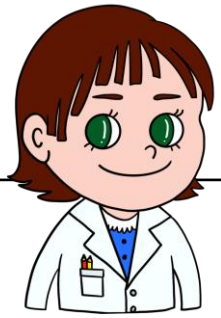

Mental Math

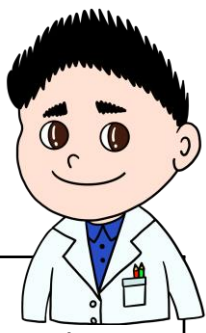

	10 more	10 less	100 more	100 less
148				
372				
199				
225				
366				
137				
219				

Preview

Challenge: Simon, Alex & Mary had 10 cars each. How many cars did they have altogether?

_____

© 2020 Slambo Resources

Name: _____

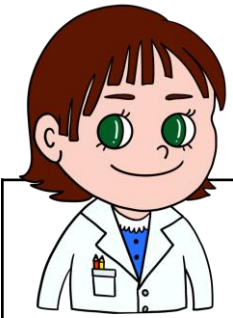

Mental Math

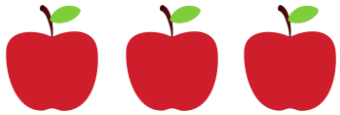

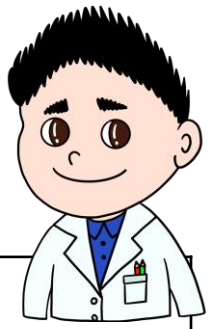

	10 more	10 less	100 more	100 less
276				
689				
897				
461				
555				
637				
875				

Preview

Challenge: Paul got $5 each week for pocket money. How much did he have after 4 weeks?

_____

© 2020 Slambo Resources

Name: _____

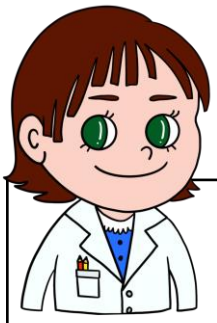

Mental Math

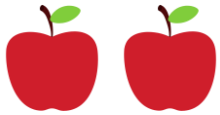

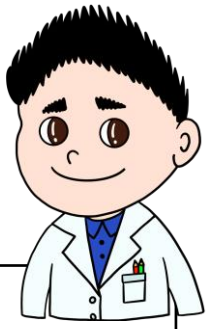

	Double	Half
14		
10		
8		
20		
100		
50		
60		

	Double	Half
22		
30		
16		
200		
40		
16		
12		

Preview

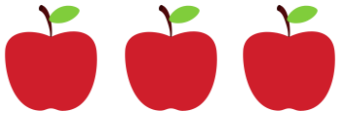

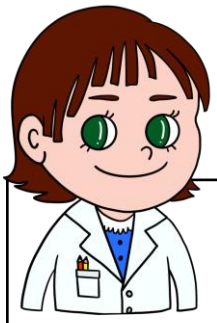

Challenge: Milly had 8 cats. They all had 2 babies each. How many kittens did she have?

_____

© 2020 Slambo Resources

Name: _____

Mental Math

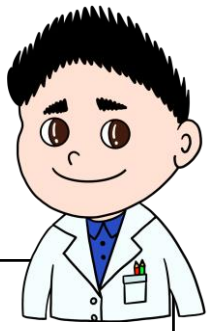

	Double	Half
120		
32		
44		
150		
80		
300		
36		

	Double	Half
66		
400		
160		
26		
18		
90		
102		

Preview

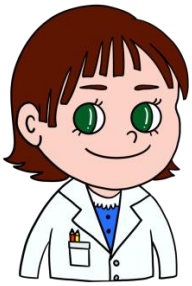

Challenge: Johnson bought 60 toys. His dad bought him the same amount. How many toys did he have altogether? _____

© 2020 Slambo Resources

Name: _____

Dice Game

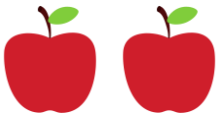

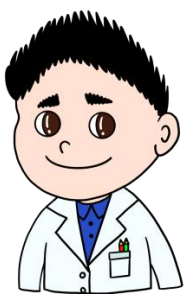

Each student has their own sheet. Roll the dice, answer the question and shade in the square. The person to the top first wins!

42 + 7	22 + 8	19 + 6	25 + 10	15 + 7	43 + 10
31 + 9	50 + 8	26 + 8	11 + 11	10 + 24	71 + 7
28 + 10	32 + 8	40 + 10	21 + 9	19 + 10	28 + 7
12 + 10	11 + 8	7 + 6	15 + 10	23 + 7	14 + 6

Preview

Addition

© 2020 Slambo Resources

Name: _____

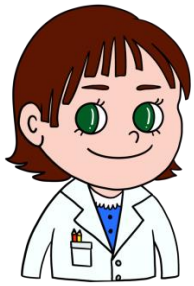

Dice Game

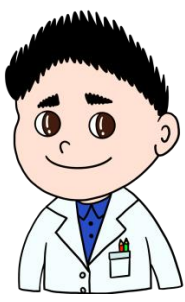

Each student has their own sheet. Roll the dice, answer the question and shade in the square. The person to the top first wins!

18 + 11	19 - 8	55 + 10	12 + 13	24 + 8	33 + 11
16 + 16	15 + 12	21 + 10	14 + 13	42 + 9	35 + 10
25 + 13	21 + 9	32 + 10	30 + 20	12 + 12	43 + 20
14 + 11	22 + 9	14 + 14	40 + 40	19 + 12	22 + 23

Preview

Addition

© 2020 Slambo Resources

Name: _____

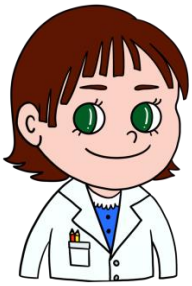

Dice Game

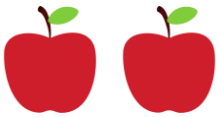

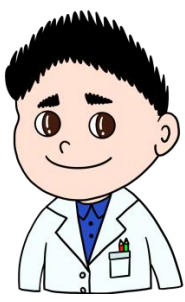

Each student has their own sheet. Roll the dice, answer the question and shade in the square. The person to the top first wins!

22 - 10	24 - 7	32 - 10	18 - 8	16 - 5	40 - 10
20 - 5	30 - 6	50 - 10	13 - 6	31 - 6	14 - 6
22 - 10	28 - 8	13 - 10	41 - 6	32 - 7	20 - 5
12 - 8	21 - 7	14 - 5	35 - 10	40 - 6	22 - 7

Preview

Subtraction

© 2020 Slambo Resources

Name: _____

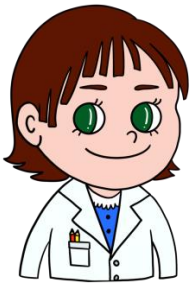

Dice Game

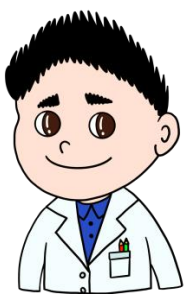

Each student has their own sheet. Roll the dice, answer the question and shade in the square. The person to the top first wins!

35 - 11	28 - 9	43 - 12	40 - 20	18 - 9	28 - 11
44 - 12	50 - 30	18 - 14	51 - 11	38 - 9	19 - 13
24 - 12	50 - 12	34 - 10	64 - 12	58 - 7	23 - 11
57 - 8	36 - 9	66 - 9	72 - 12	60 - 20	31 - 11

Preview

Subtraction

© 2020 Slambo Resources

Name: _____

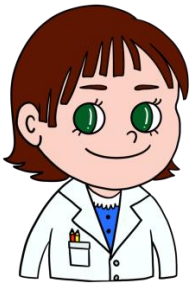

Dice Game

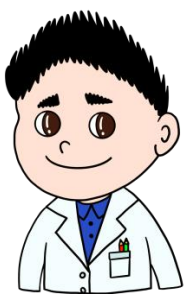

Each student has their own sheet. Roll the dice, answer the question and shade in the square. The person to the top first wins!

34 + 11	53 + 12	15 + 15	20 + 40	17 + 13	19 + 12
27 - 12	34 - 13	55 - 11	45 - 20	18 - 13	43 - 13
23 + 20	36 + 13	16 + 12	25 + 15	8 + 19	22 + 14
40 - 30	27 - 11	39 - 12	55 - 8	49 - 13	23 - 14

Preview

Addition & Subtraction

© 2020 Slambo Resources

Name: _____

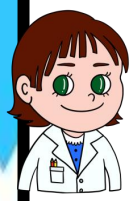

Mental Math Wheel

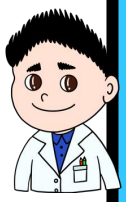

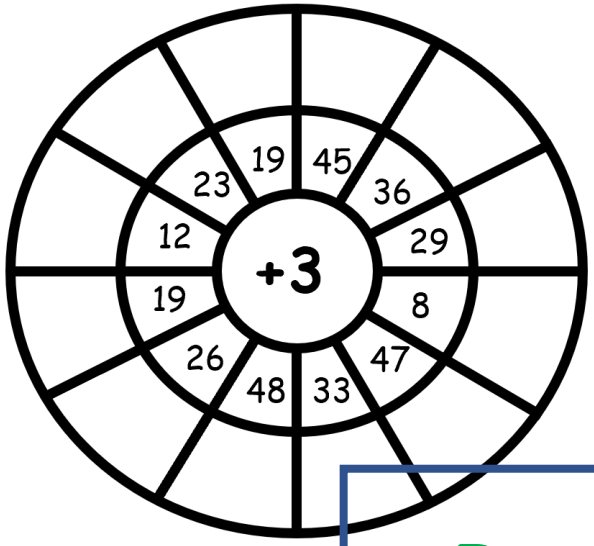

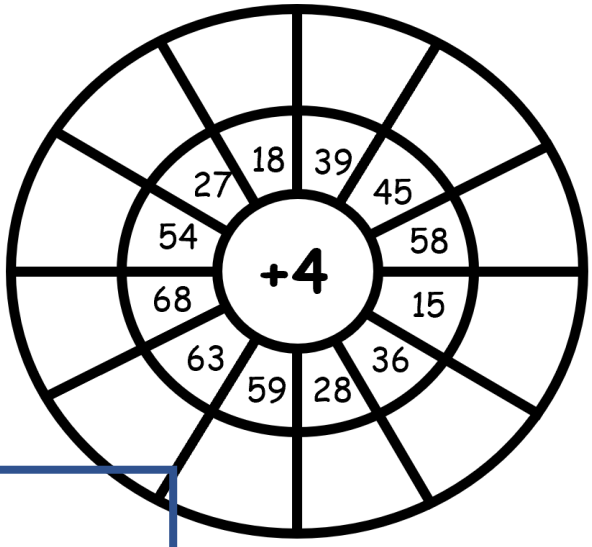

Preview

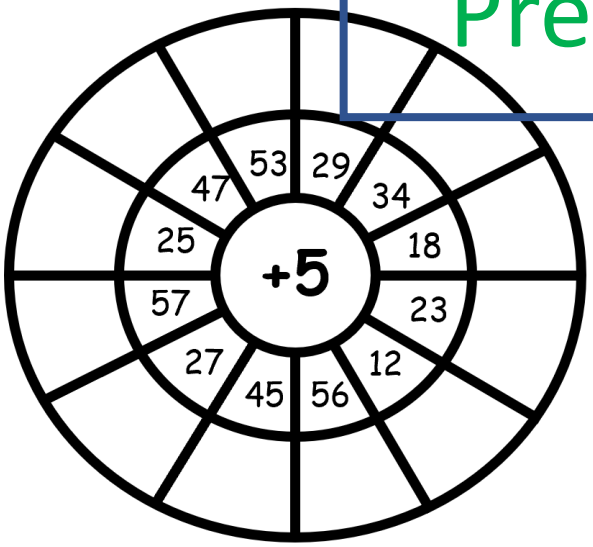

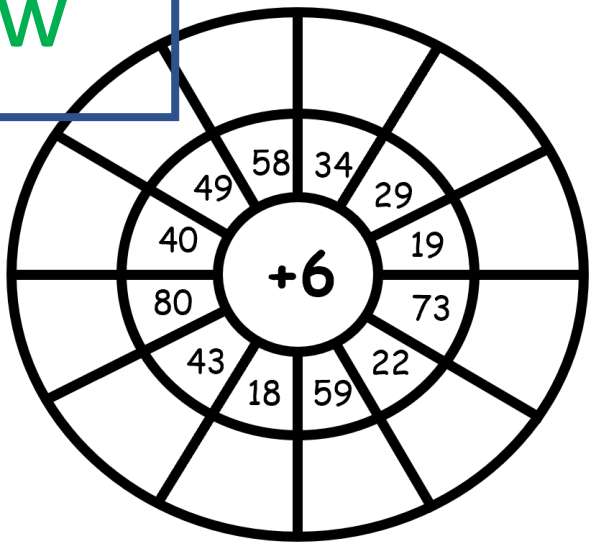

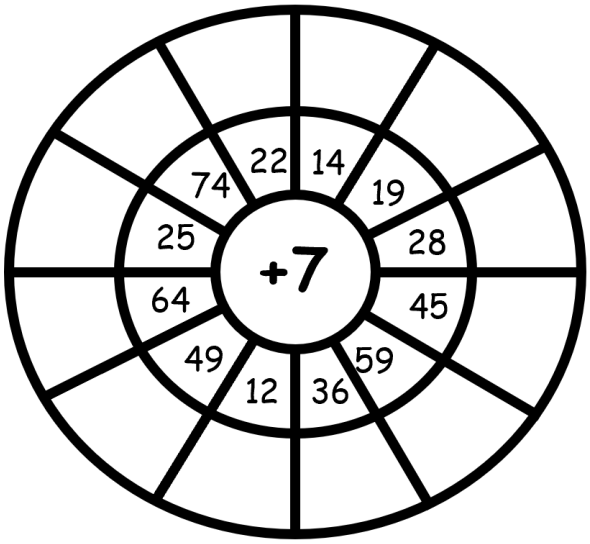

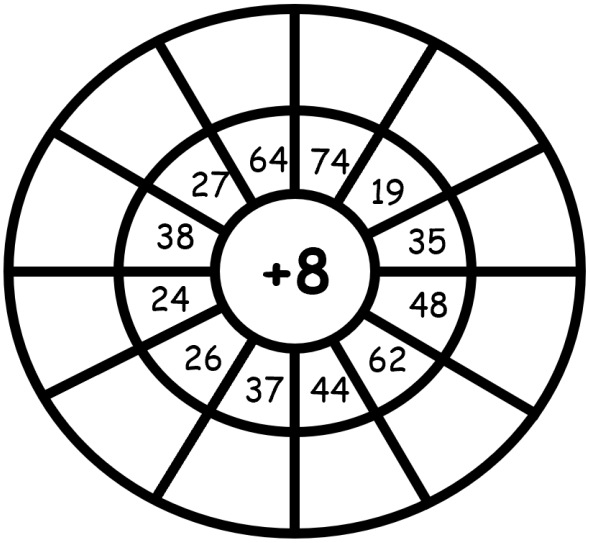

© 2020 Slambo Resources

Name: _____

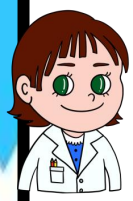

Mental Math Wheel

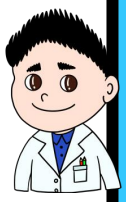

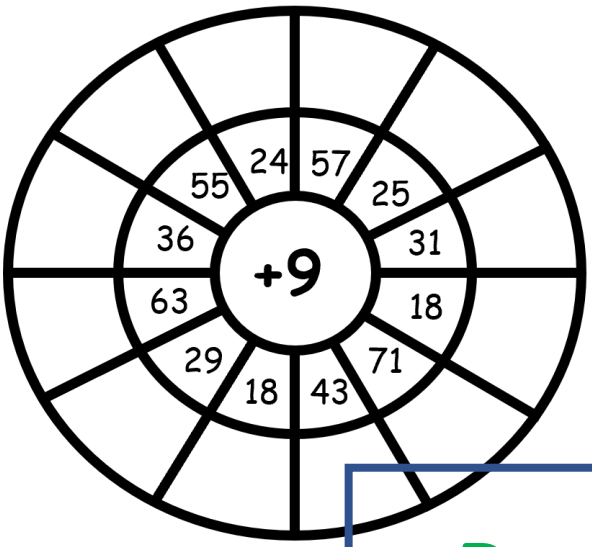

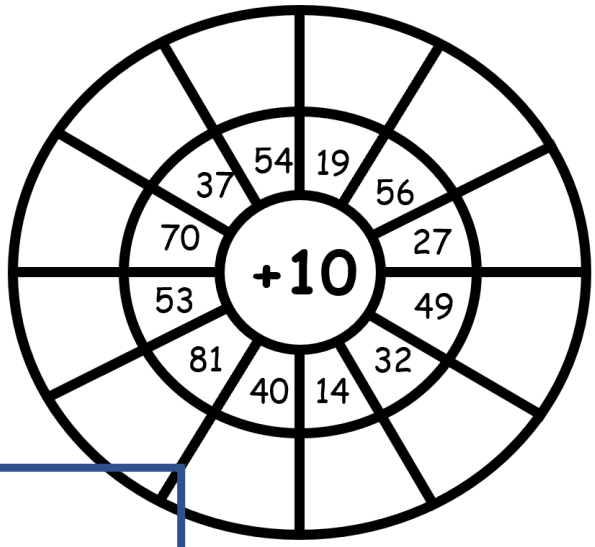

Preview

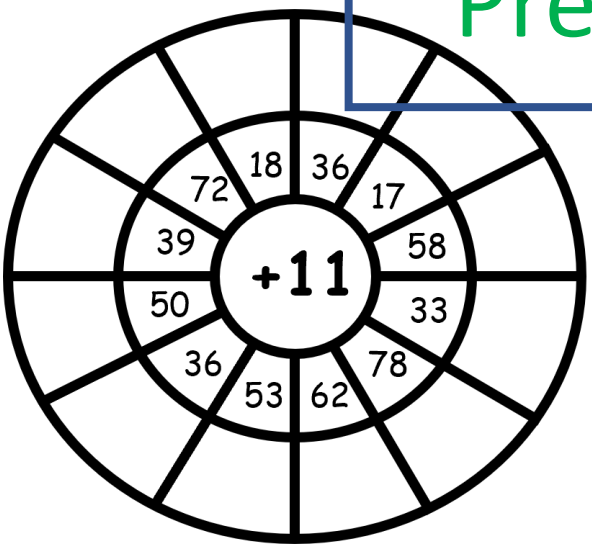

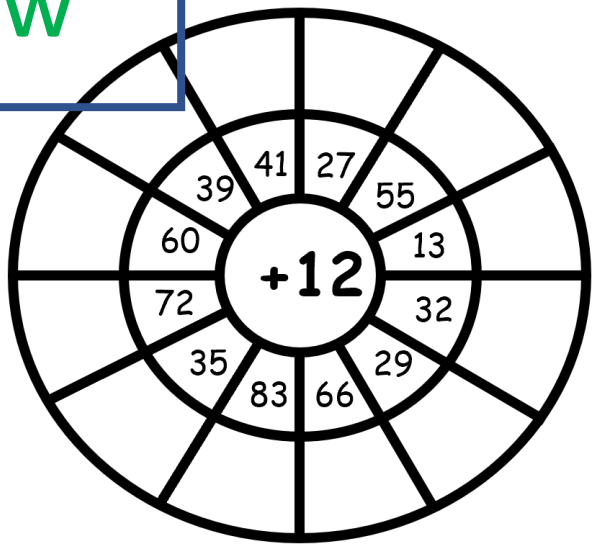

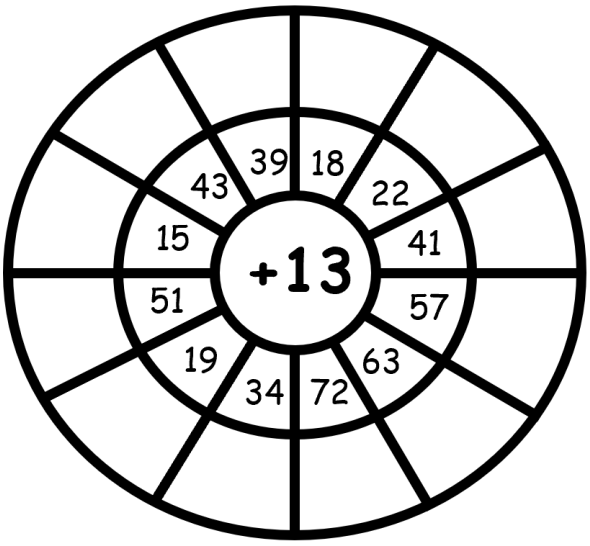

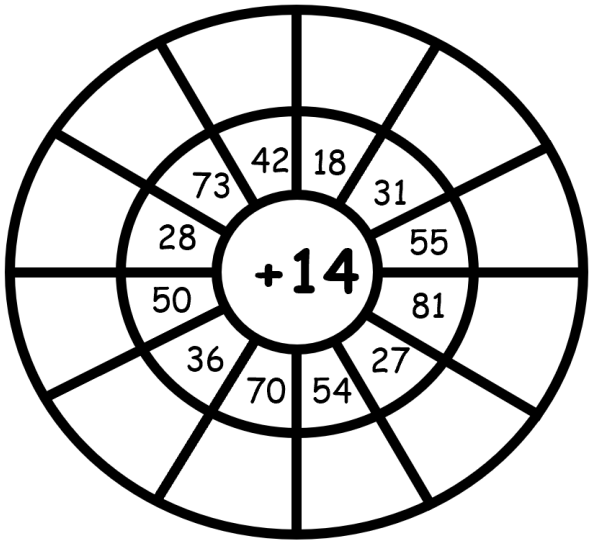

© 2020 Slambo Resources

Name: _____

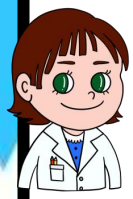

Mental Math Wheel

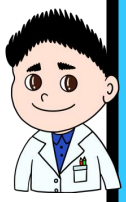

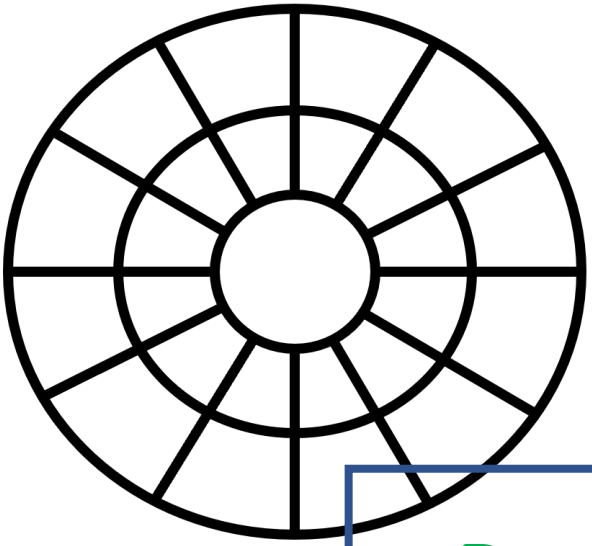

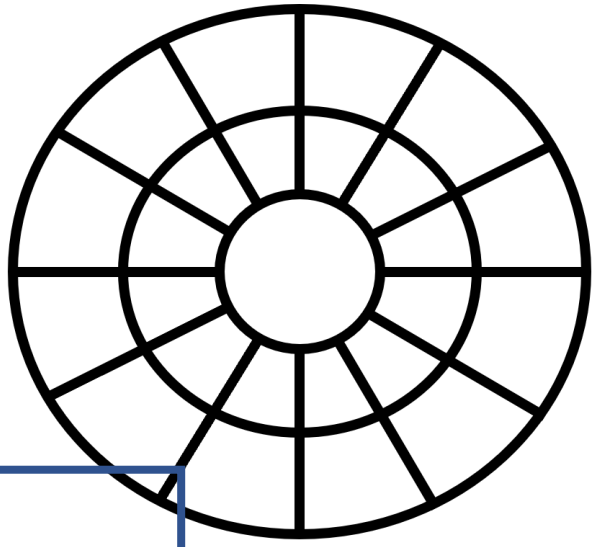

Preview

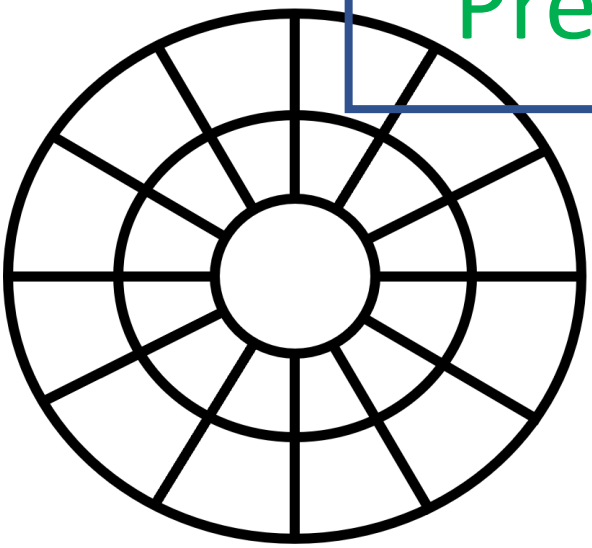

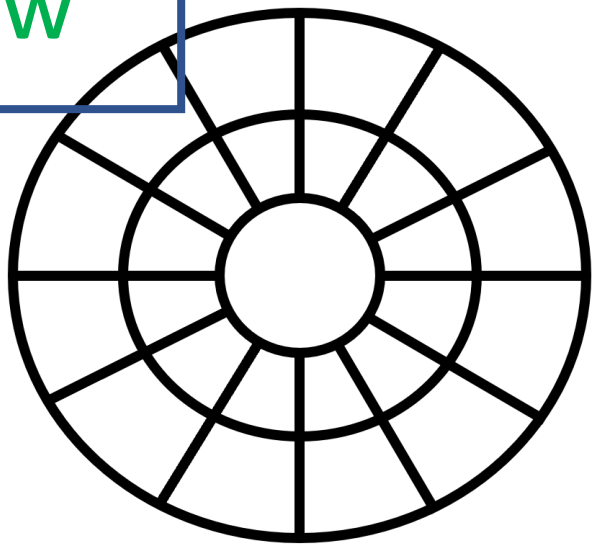

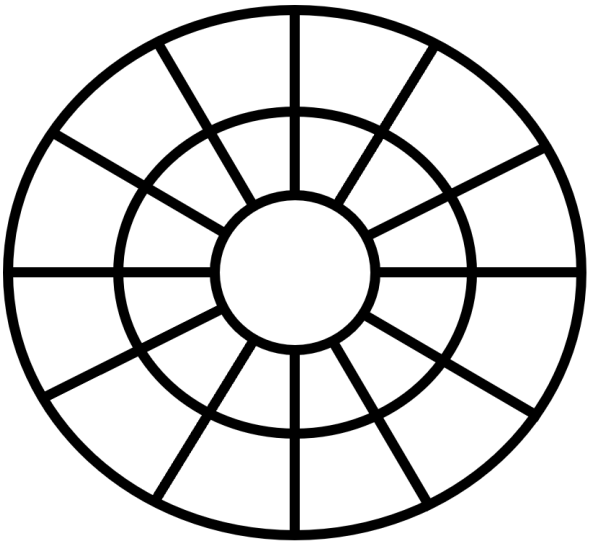

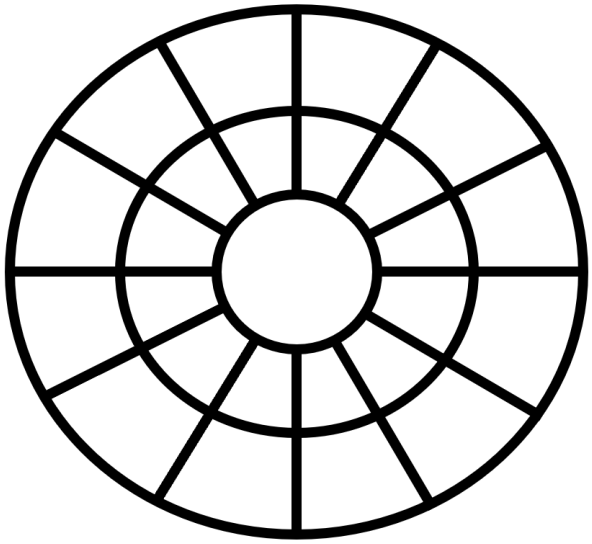

© 2020 Slambo Resources

Name: _____

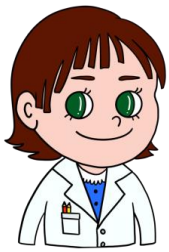

Mental Math Squares

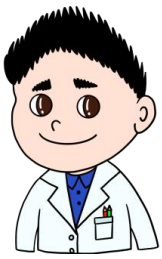

Add numbers across and down to fill the empty boxes. The first one is done.

7	2	9
3	4	7
10	6	16

5	5	
6	8	

Preview

8	2	
5	7	

3	6	
6	9	

5	7	
4	4	

6	9	
5	3	

© 2020 Slambo Resources

Name: _____

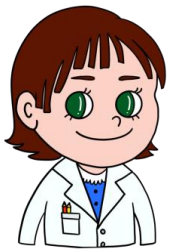

Mental Math Squares

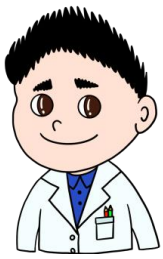

Add numbers across and down to fill the empty boxes.

15	8	
15	11	

12	11	
16	10	

Preview

12	18	
8	20	

14	7	
16	8	

15	12	
20	10	

13	8	
15	12	

© 2020 Slambo Resources

Name: _____

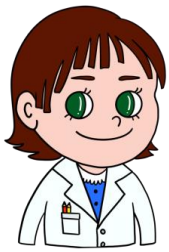

Mental Math Squares

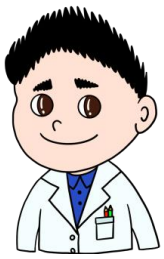

Add numbers across and down to fill the empty boxes.

24	16	
22	12	

31	20	
19	20	

Preview

21	15	
11	19	

32	15	
12	24	

25	25	
25	15	

34	9	
14	12	

© 2020 Slambo Resources

Name: _____

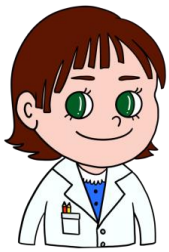

Mental Math Squares

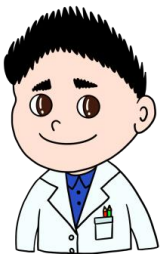

Add numbers across and down to fill the empty boxes.

Preview

© 2020 Slambo Resources